Count the coins.

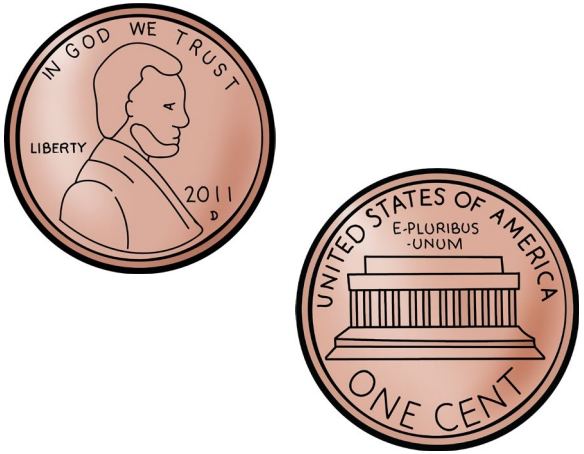

What is the value?

2¢	3¢	4¢

You Did It!

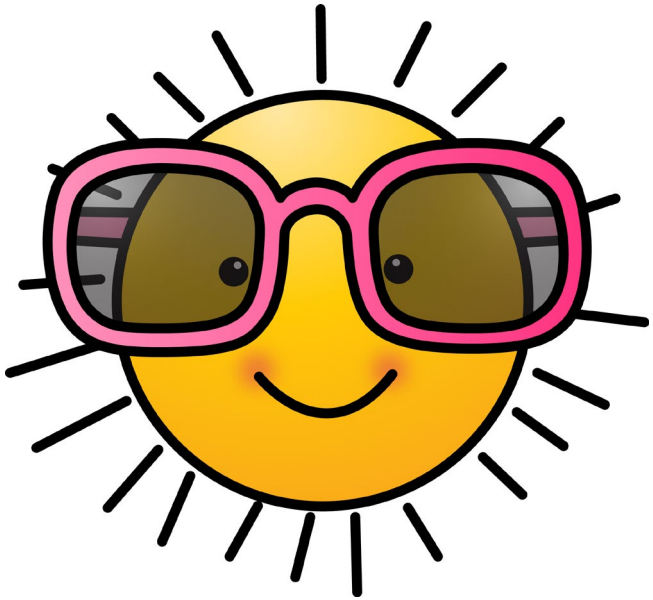

Try Again

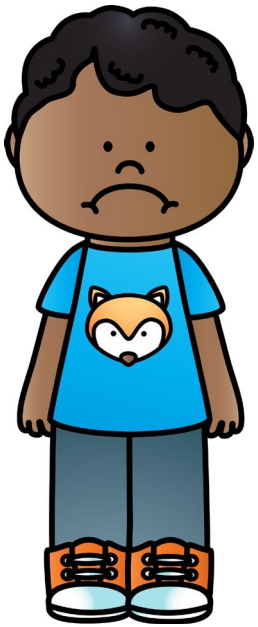

Count the coins.

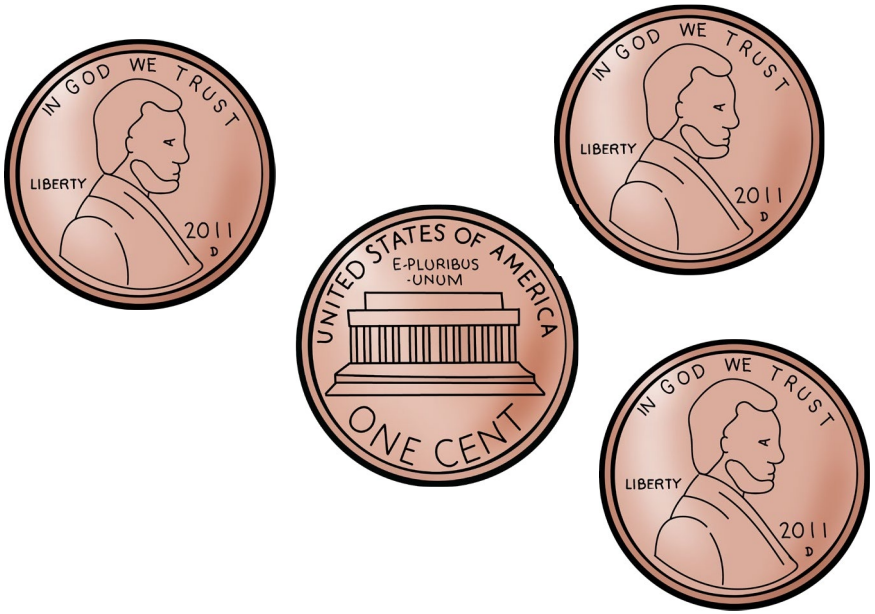

What is the value?

5¢	6¢	4¢

You're Awesome!

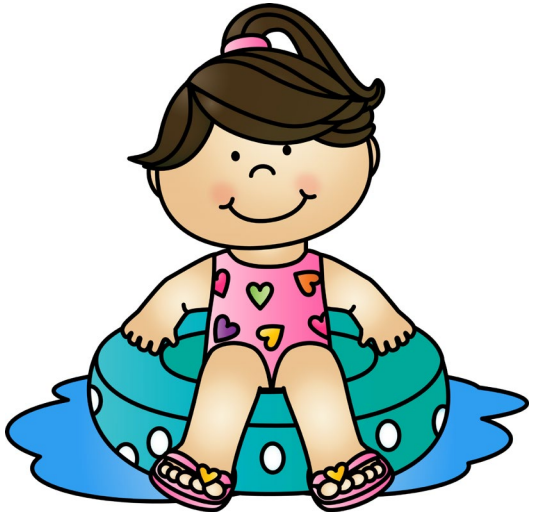

Almost...

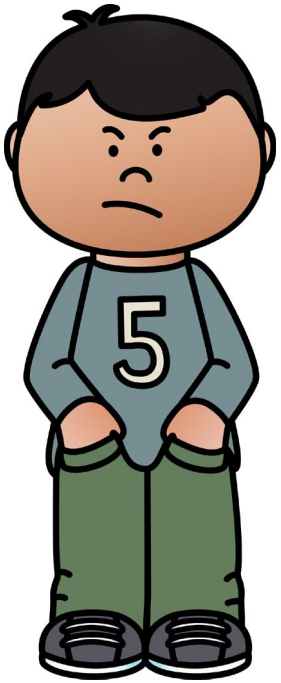

Count the coins.

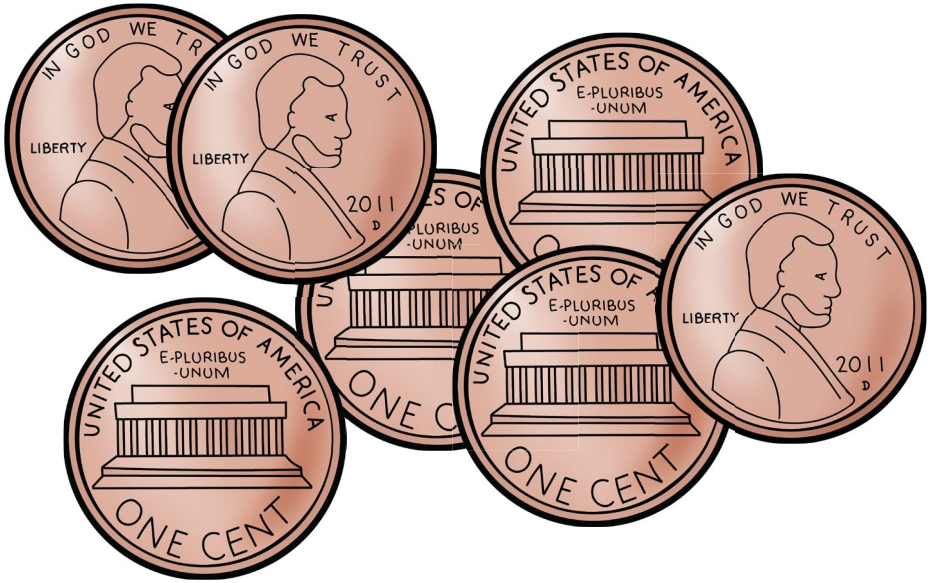

What is the value?

7¢	**8¢**	**6¢**

You Rock!

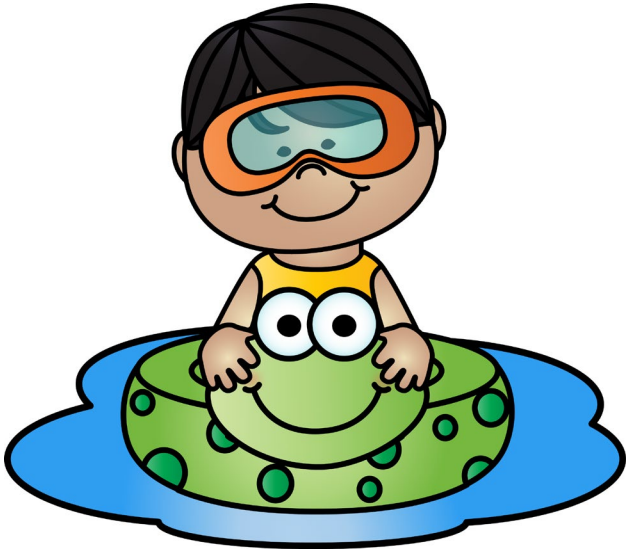

You Can Do It!

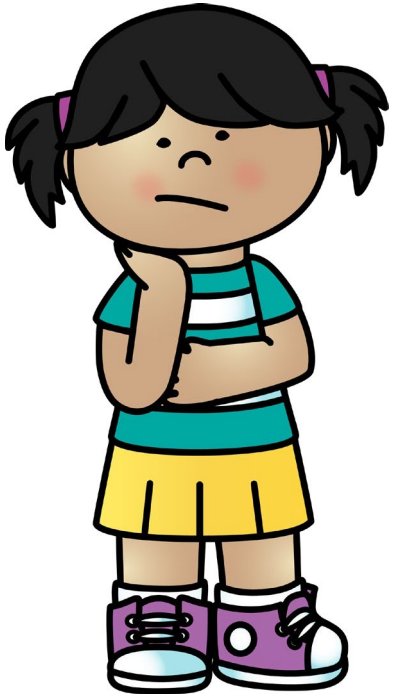

Count the coins.

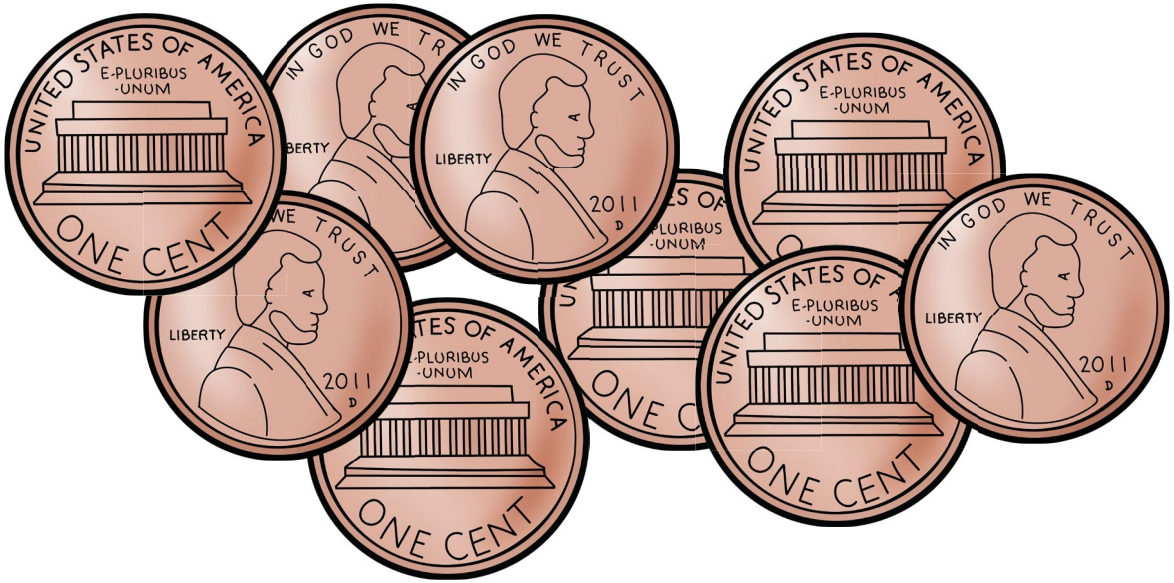

What is the value?

10¢	9¢	8¢

Super Job!

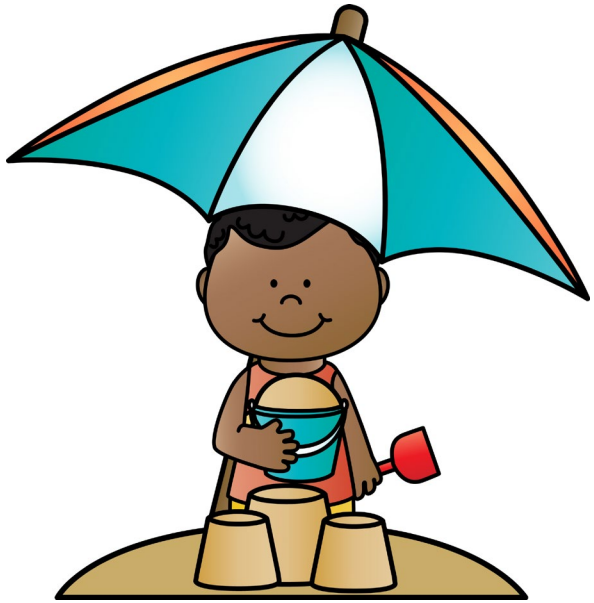

Oops!

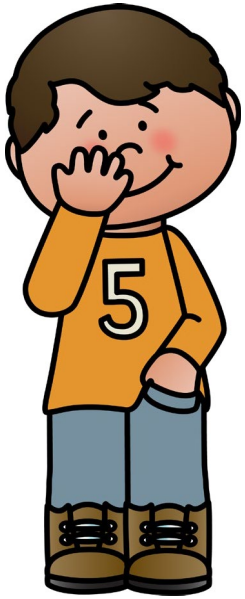

Count the coins.

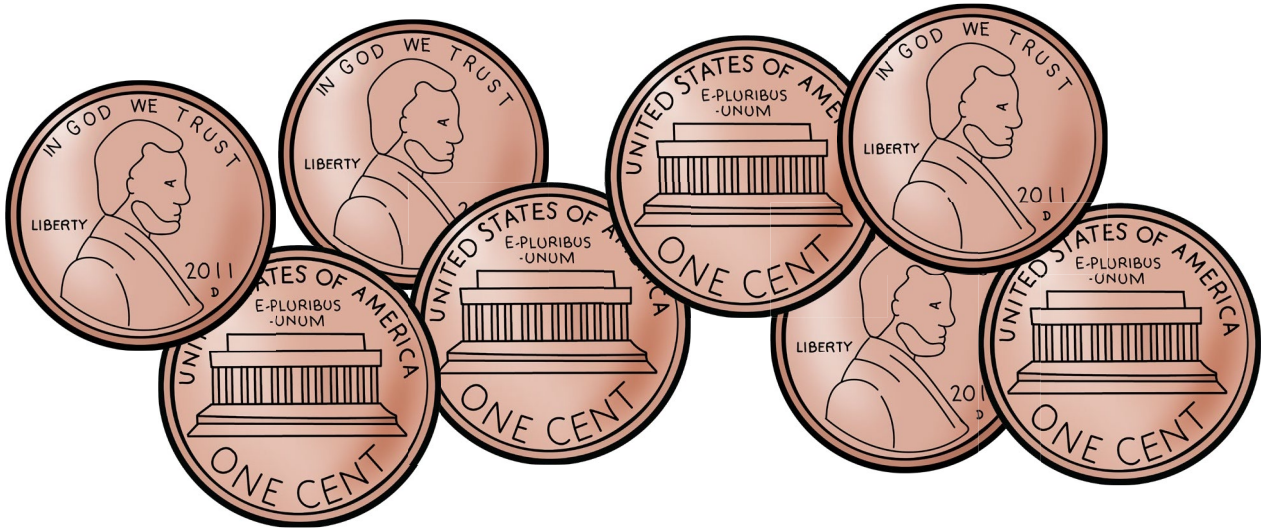

What is the value?

11¢	8¢	10¢

You Did It!

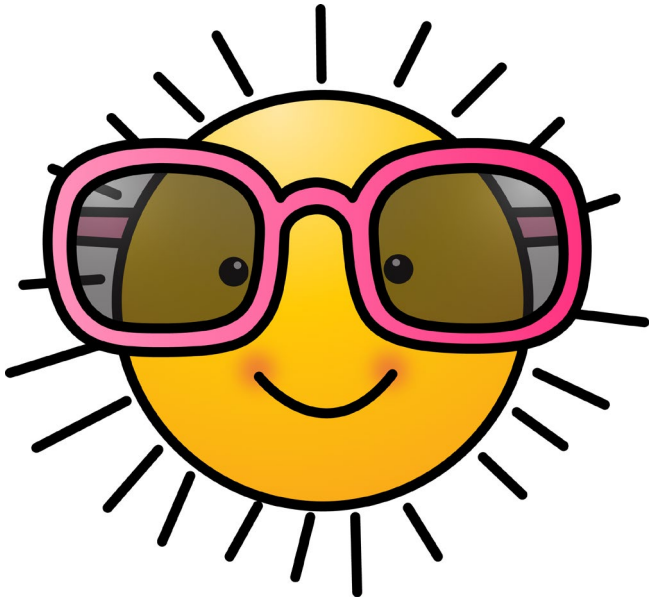

Try Again

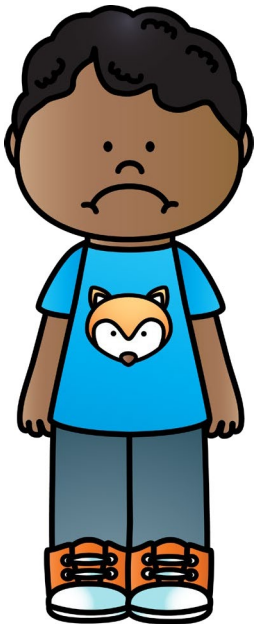

Count the coins.

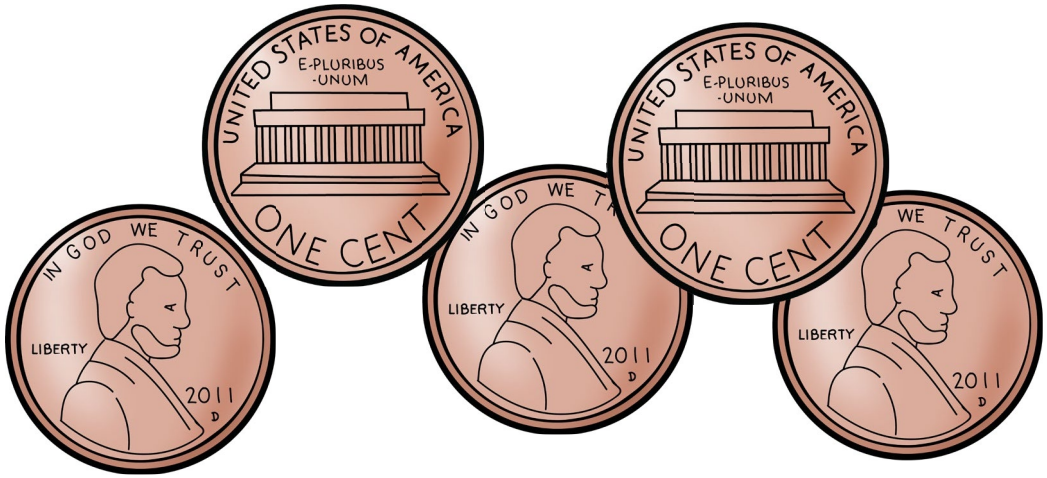

What is the value?

6¢	**5¢**	**4¢**

You're Awesome!

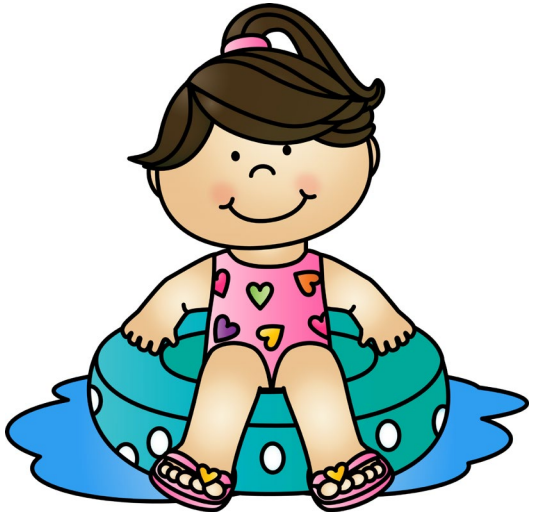

Almost...

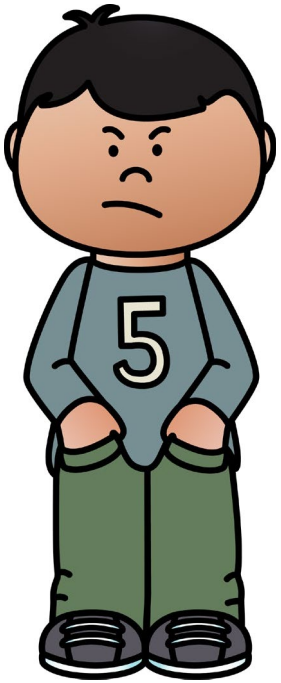

Count the coins.

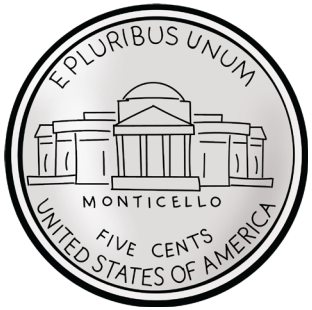

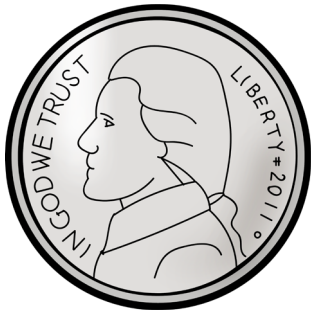

What is the value?

10¢	15¢	20¢

You Rock!

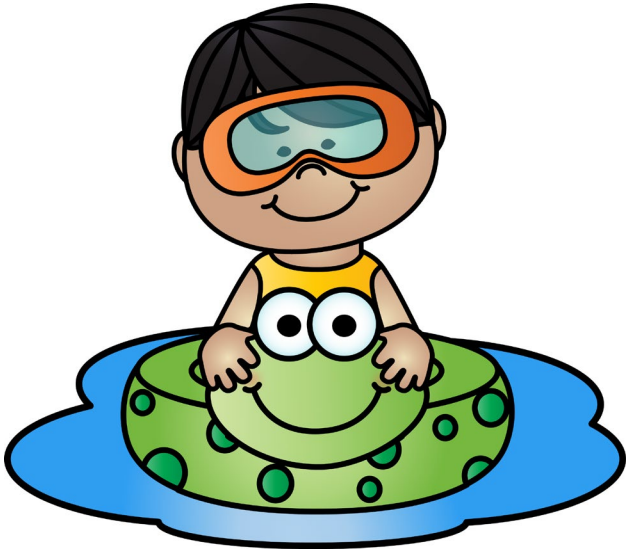

You Can Do It!

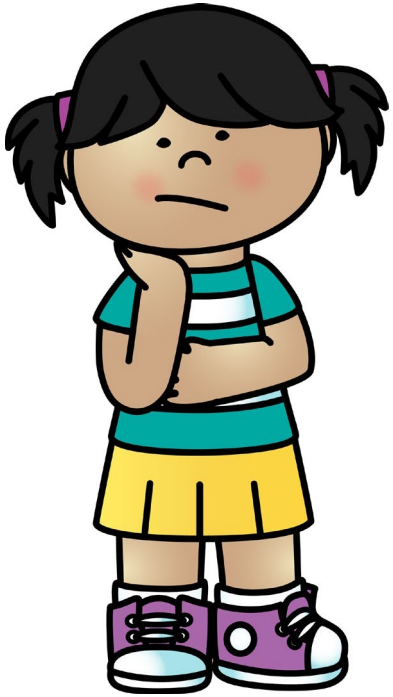

Count the coins.

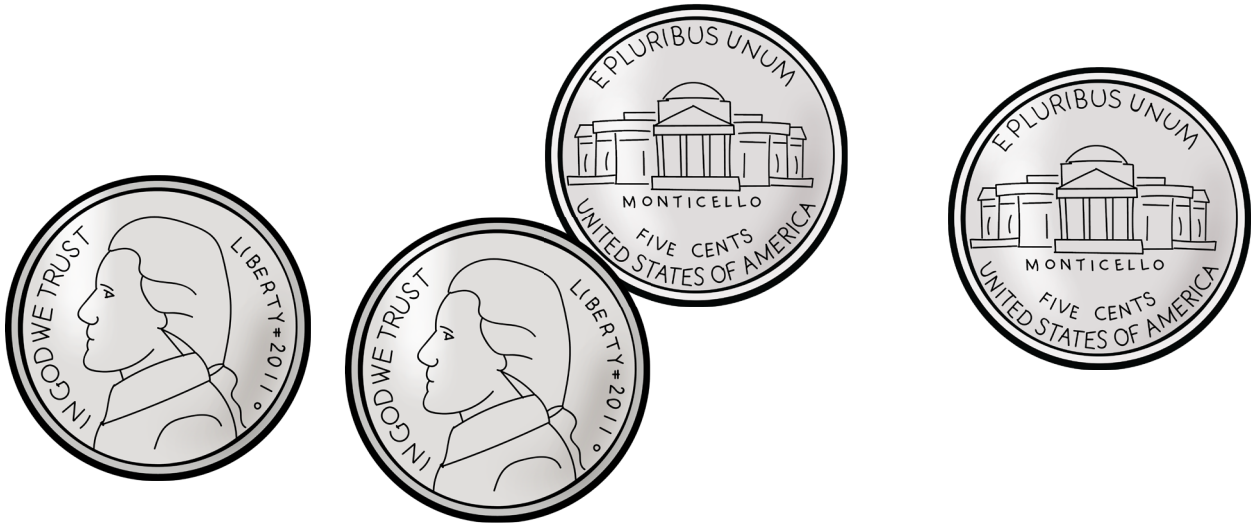

What is the value?

15¢	**25¢**	**20¢**

Super Job!

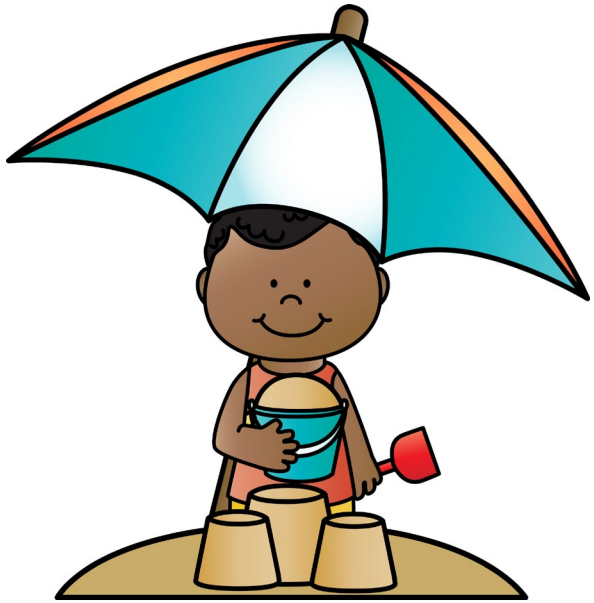

Oops!

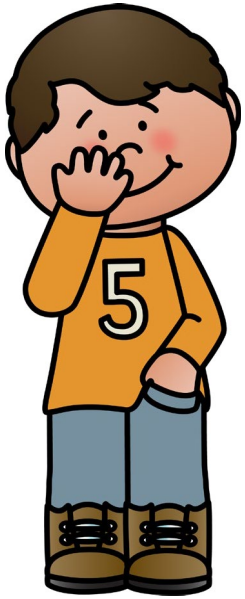

Count the coins.

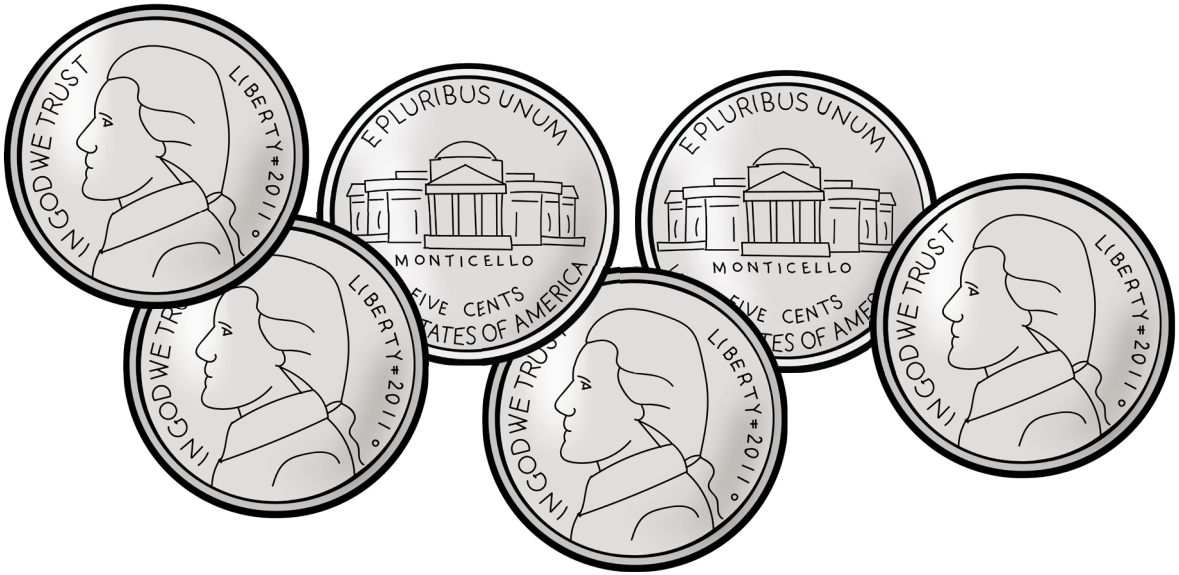

What is the value?

30¢	35¢	40¢

You Did It!

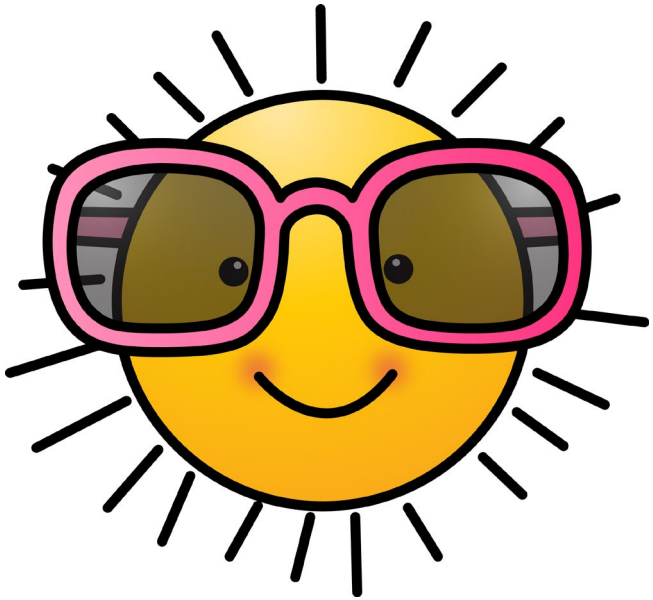

Try Again

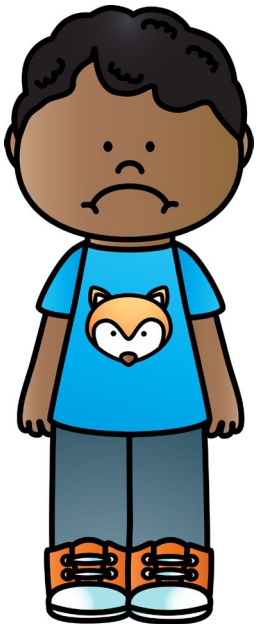

Count the coins.

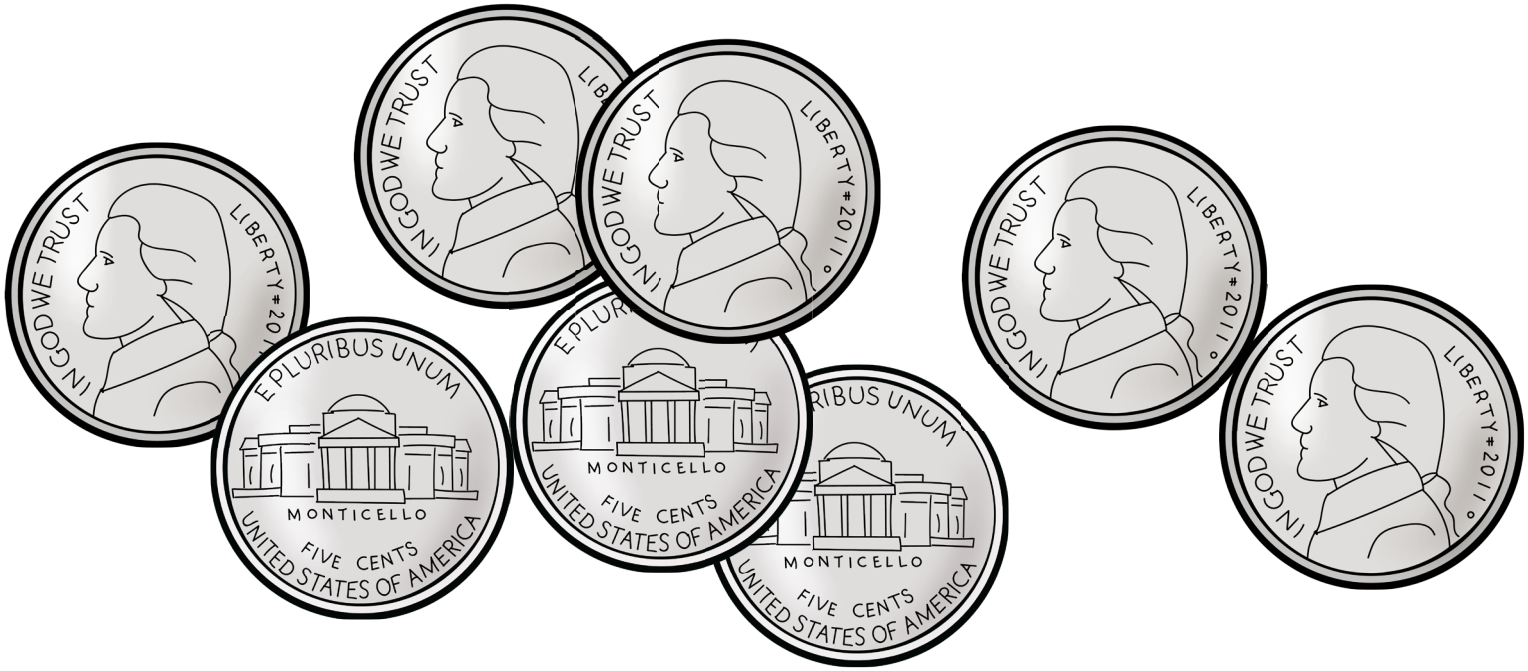

What is the value?

30¢	**45¢**	**40¢**

You're Awesome!

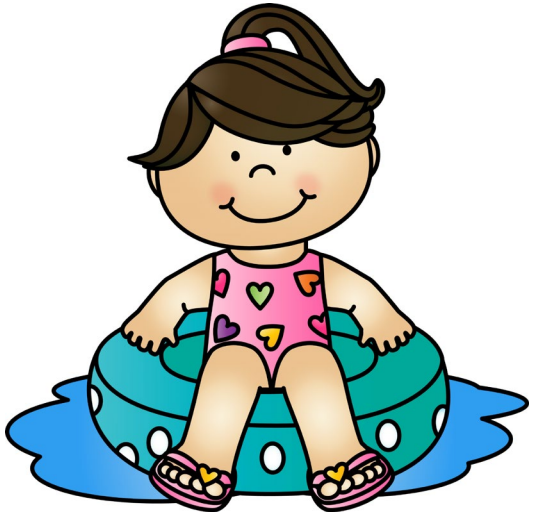

Almost...

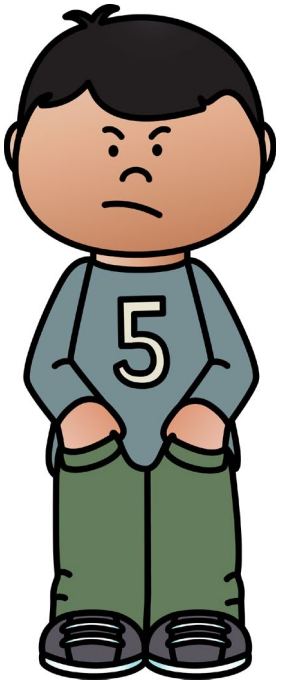

Count the coins.

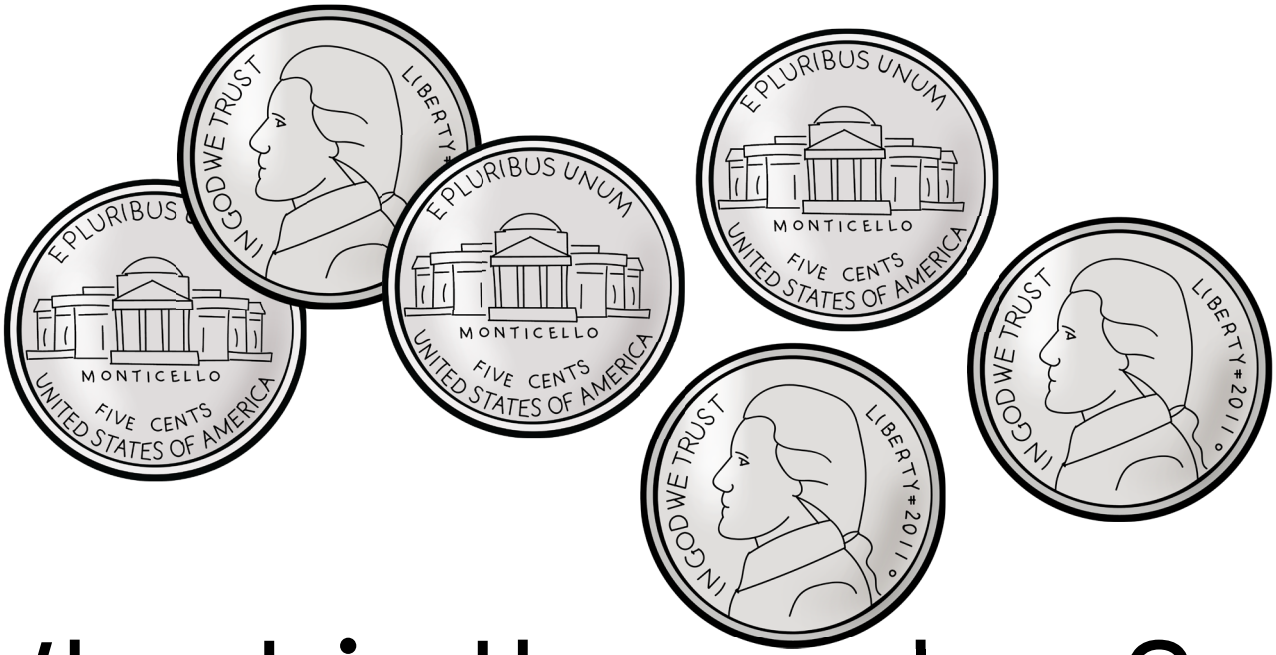

What is the value?

30¢	**35¢**	**50¢**

You Rock!

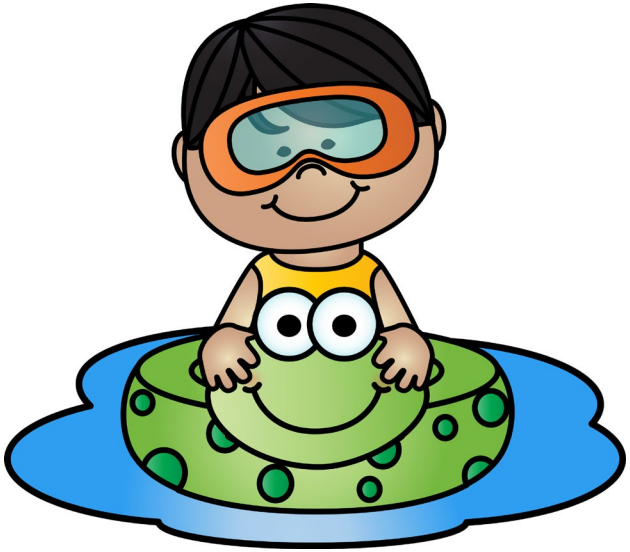

You Can Do It!

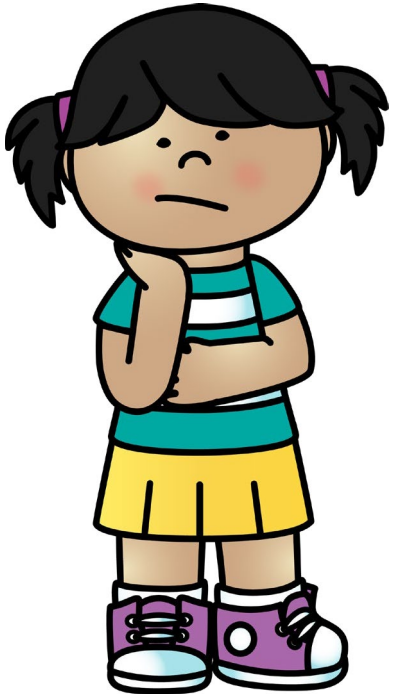

Count the coins.

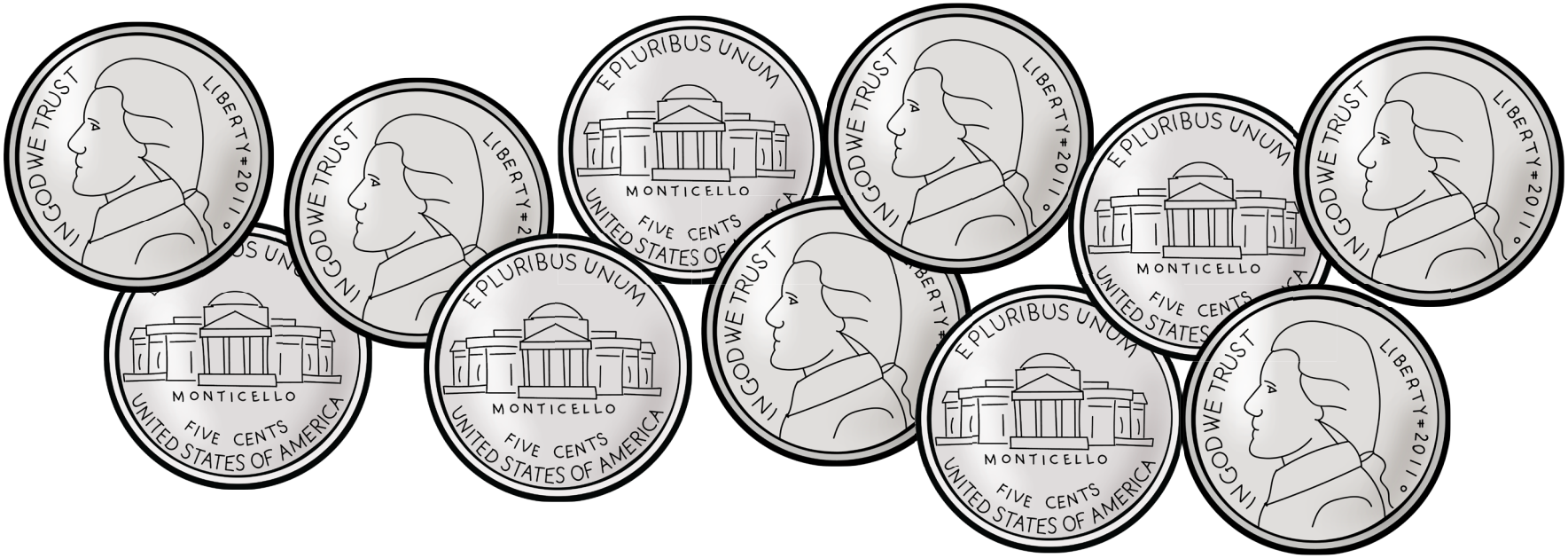

What is the value?

55¢	**60¢**	**50¢**

Super Job!

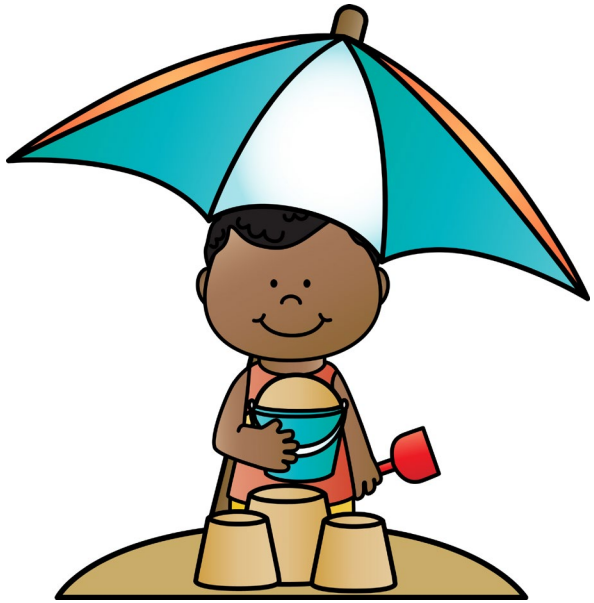

Oops!

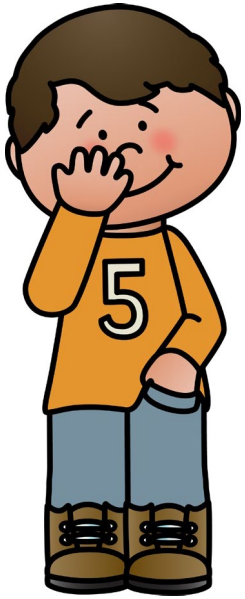

Your Finished!

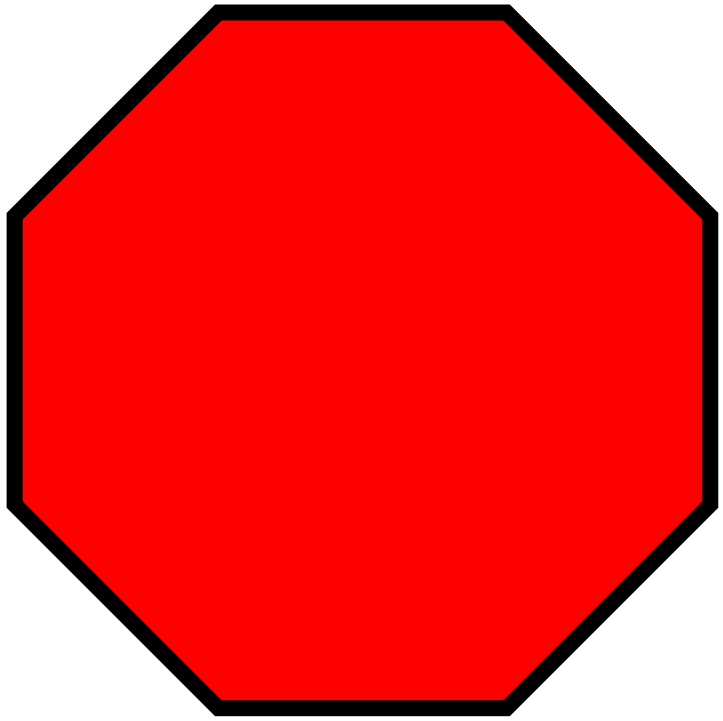

Congratulations!